Year 1 Answers w/c 18th January 2021

Maths lesson 1

Add by making 10

1 The ten frames show that 6 + 7 is the same as 10 + 3

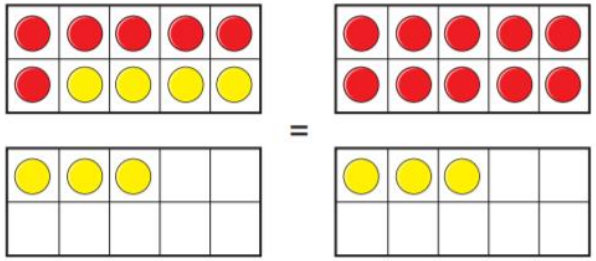

Draw counters to show that 5 + 6 is the same as 10 + 1

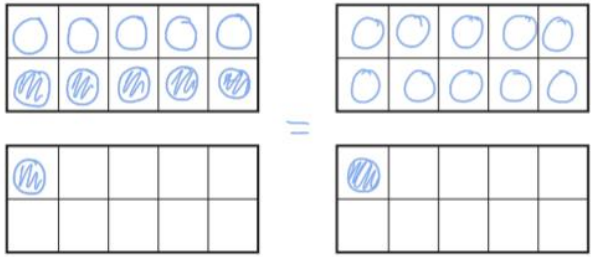

2 Complete the additions.
Use ten frames to help you.

a) 8 + 3 = 10 + 1

b) 9 + 7 = 10 + 6

c) 7 + 5 = 10 + 2

d) 6 + 8 = 10 + 4

3 Use number bonds to complete the additions.
The first one has been done for you.

a)

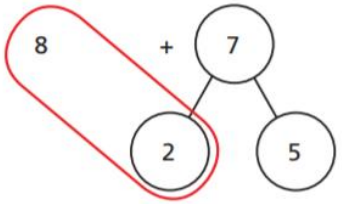

10 + 5 = 15

b)

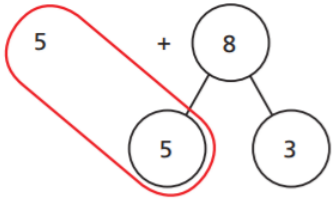

10 + 3 = 13

c)

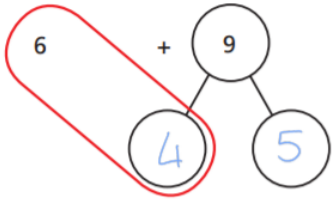

10 + 5 = 15

© White Rose Maths 2019

Maths lesson 2

Subtraction – not crossing 10

White Rose Maths

1 Cross out counters to work out the subtractions.

a)

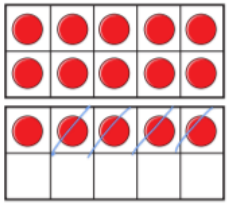

15 – 4 = 11

b)

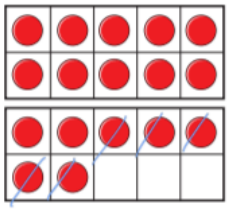

17 – 5 = 12

c)

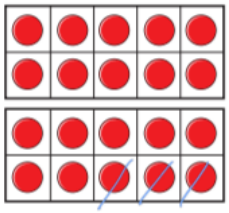

17 = 20 – 3

2

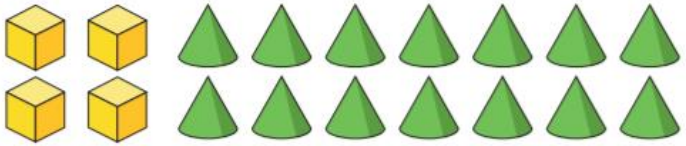

Teddy has these shapes.

He gives Eva 3 cones.

How many cones does Teddy have left?

14 – 3 = 11

Teddy has 11 cones left.

3 Complete the subtractions.

a) 13 – 2 = 11

b) 14 – 3 = 11

c) 15 – 4 = 11

d) 16 – 5 = 11

What do you notice?

Use this to fill in the missing numbers.

17 – 6 = 11

19 – 8 = 11

Maths lesson 3

Y1 – Spring – Block 1 – Subtraction – not crossing 10 (counting back) Answers

Question	Answer
1	a) 11 b) 11 c) 10
2	a) 11 b) 14 c) 14
3	18 – 6 = 12

Maths lesson 4

Y1 – Spring – Block 1 – Subtraction – crossing 10 (counting back) Answers

Question	Answer
1	8
2	a) 8 b) 7 c) 5
3	a) 7 b) 7 c) 3
4	Kim takes 8 toys out of the box.

Maths lesson 5

question	answer	marks	notes
1. Complete the following number sequence: 2, 4, 6, 8, _____, _____			
1	10, 12	1	**National Curriculum Objective:** Count in multiples of twos, fives and tens (Year 1)
2. Write the number that is one less than 63.			
2	62	1	**National Curriculum Objective:** Given a number, identify one more and one less (Year 1)
3. On your sheet you can see four shapes. Mark all the three sided shapes with a cross.			
3	Cross in both triangles.	1	**National Curriculum Objective:** Read and write numbers from 1 to 20 in numerals and words (Year 1)
4. I would like 10 beads. I have already drawn some. Can you add some more to give me a total of 10?			
4	3 more beads added	1	**National Curriculum Objective:** Represent and use number bonds and related subtraction facts within 20 (Year 1)
5. Write the number 39.			
5	39 - tens and ones must be in correct place, numbers may be reversed.	1	**National Curriculum Objective:** Count, read and write numbers to 100 in numerals (Year 1)
6. Have a look at the coins on your sheet. How much money is there?			
6	7p	1	**National Curriculum Objective:** Recognise and know the value of different denominations of coins and notes (Year 1)
7. Have a look at the months of the year on your sheet. One is missing from this sequence. Which month is missing: April, May or August?			
7	April	1	**National Curriculum Objective:** Recognise and use language relating to dates, including days of the week, weeks, months and years (Year 1)
8. Draw a line from the shapes to the right fractions.			
8	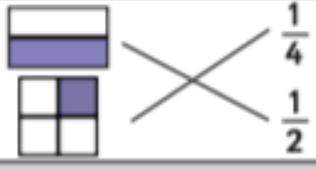	1	**National Curriculum Objective:** Recognise, find and name a quarter as one of four equal parts of an object, shape or quantity (Year 1)
total		8	

English lesson 1

Comprehension questions

1. Why can't humans live in Antarctica? **It is too cold.**
2. How many species of penguins live in Antarctica? **7**
3. Why are leopard seals called leopard seals? **They are spotty/they look spotty like a leopard.**
4. What is a group of dolphin or whales called? **A pod**
5. What is the other name for an Orca? **A Killer whale**

Reading lesson 1 - Art

1. How does Simon Beck make huge geometric patterns in the snow? **Using his feet in the snow.**
2. Up to how many hours of walking can it take to complete one pattern? **Up to 12 hours.**
3. What does the word transient mean? **It doesn't stay around forever.**

Reading lesson 2 – DT

1. What does the word 'pivot' mean? **To turn or rotate.**
2. Find and copy two things that a wedge is used for. **Chopping wood and holding a door open.**
3. Complete the sentence: 'Wheels come in different sizes, but only one _____'**But only one shape**.

Reading lesson 3 – Music

1. Who painted the picture entitled 'Sunrise'? **Claude Monet.**
2. True of false, Impressionism copies an image directly? **False.**
3. What is French for 'The Sea'? **La Mer.**

Reading lesson 4 – Science

1. What 3 important things does a habitat provide for an animal? **Food, shelter and a safe place.**
2. Using the information in the text, name 3 predators that might try and eat a frog. **Otters, birds and fish.**
3. How does long grass help lions? **It hides/camouflages them whilst they hunt their prey.**
4. What colour is a panda's fur? **Black and white.**

Reading lesson 5 - PE

1. Find and copy the rest of the sentence. Be active every day and your body will... **thank you later.**
2. What is the heart's main job? **Delivering oxygen to all parts of your body.**
3. What happens if you eat more calories than your body needs? **It may be stored as excess fat.**
4. How can exercise make you feel? **It can make you feel happier.**